2.9 I've Got a Fill-in

A Practice Understanding Task

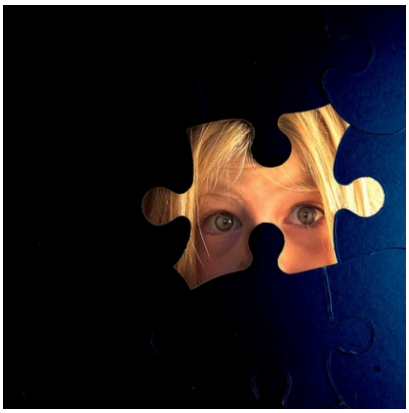

© 2013 www.flickr.com/photos/darkmatter

For each problem below, you are given a piece of information that tells you a lot. Use what you know about that information to fill in the rest.

1. You get this:	Fill in this:
$y = x^2 - x - 12$	Factored form on the equation:
	Graph of the equation:

Mathematics Vision Project
Licensed under the Creative Commons Attribution CC BY 4.0

mathematicsvisionproject.org

2.	You get this:	Fill in this:
	$y = x^2 - 6x + 3$	Vertex form of the equation:
		Graph of the equation:

3.	You get this:	Fill in this:
	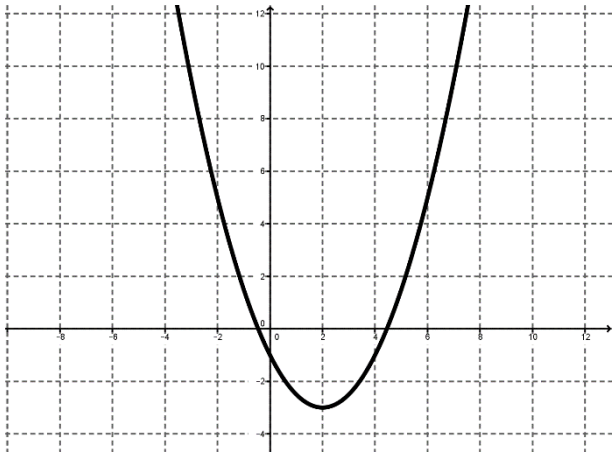	Vertex form of the equation:
		Standard form of the equation:

Mathematics Vision Project
Licensed under the Creative Commons Attribution CC BY 4.0

mathematicsvisionproject.org

4. You get this:	Fill in this:
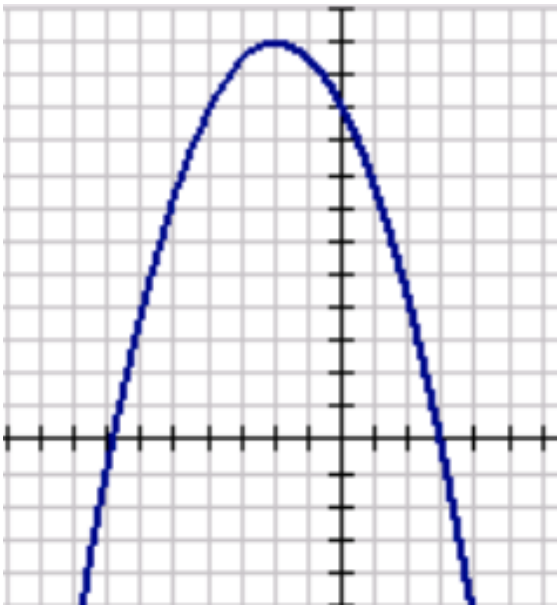	Factored form of the equation:
	Standard form of the equation:

5. You get this:	Fill in this:
$y = -x^2 - 6x + 16$	Either form of the equation other than standard form.
	Vertex of the parabola
	x-intercepts and y-intercept

Mathematics Vision Project
Licensed under the Creative Commons Attribution CC BY 4.0

mathematicsvisionproject.org

6. You get this:	Fill in this:
$y = 2x^2 + 12x + 13$	Either form of the equation other than standard form.
	Vertex of the parabola
	x-intercepts and y-intercept

7. You get this:	Fill in this:
$y = -2x^2 + 14x + 60$	Either form of the equation other than standard form.
	Vertex of the parabola
	x-intercepts and y-intercept

Mathematics Vision Project
Licensed under the Creative Commons Attribution CC BY 4.0

mathematicsvisionproject.org