Warm Up 5.1

Graph each of the functions.

1. $f(x) = -2x + 5$

2. . $h(x) = 5(3)^x$

Solve each equation.

3. $3x - 12 = -4x + 23$

4. $3^x = 81$

5. What is a solution to an equation?

Warm Up 5.1

Graph each of the functions.

1. $f(x) = -2x + 5$

2. . $h(x) = 5(3)^x$

Solve each equation.

3. $3x - 12 = -4x + 23$

4. $3^x = 81$

5. What is a solution to an equation?